University of Mumbai's
Garware Institute of Career Education and Development
P.G. Diploma in Interior Design (PGDID)
AY - 2022-2023
Entrance Exam (1st Round)

Date: 27/06/2022 **Time: 11.00 AM to 12.00 PM** **Marks: 50**

STUDENT NAME (First name – Last name) _____

SEAT NUMBER _____

EMAIL – ID _____

STUDENT MOBILE NUMBER (WhatsApp) _____

Q 1. If 12 inches = 304.8 mm, then how much is 15.5 inches? (Tick the correct option.) **(2)**

a) 186 mm b) 4724.4 mm

c) 393.7 mm d) 19.66 mm

Q 2. 2x2 feet Vitrified floor tiles cost Rs. 732/box. If the number of tiles per box is 4, then what is the cost of 6 such boxes? **(2)**

a) Rs. 4,392 b) Rs. 183

c) Rs. 122 d) Rs. 2,928

Q 3. Write your first name in English in any font. Height of the lettering should be 2.5 cm. You may decorate and shade it in black and white. **(10)**

Ans:

Q 4. Draw how the object looks from arrow side. **(6)**

A)	ANSWER
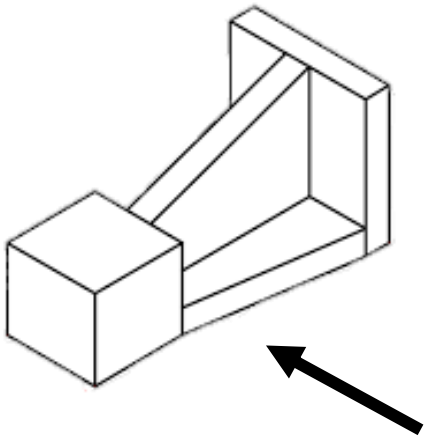	

Q 5.

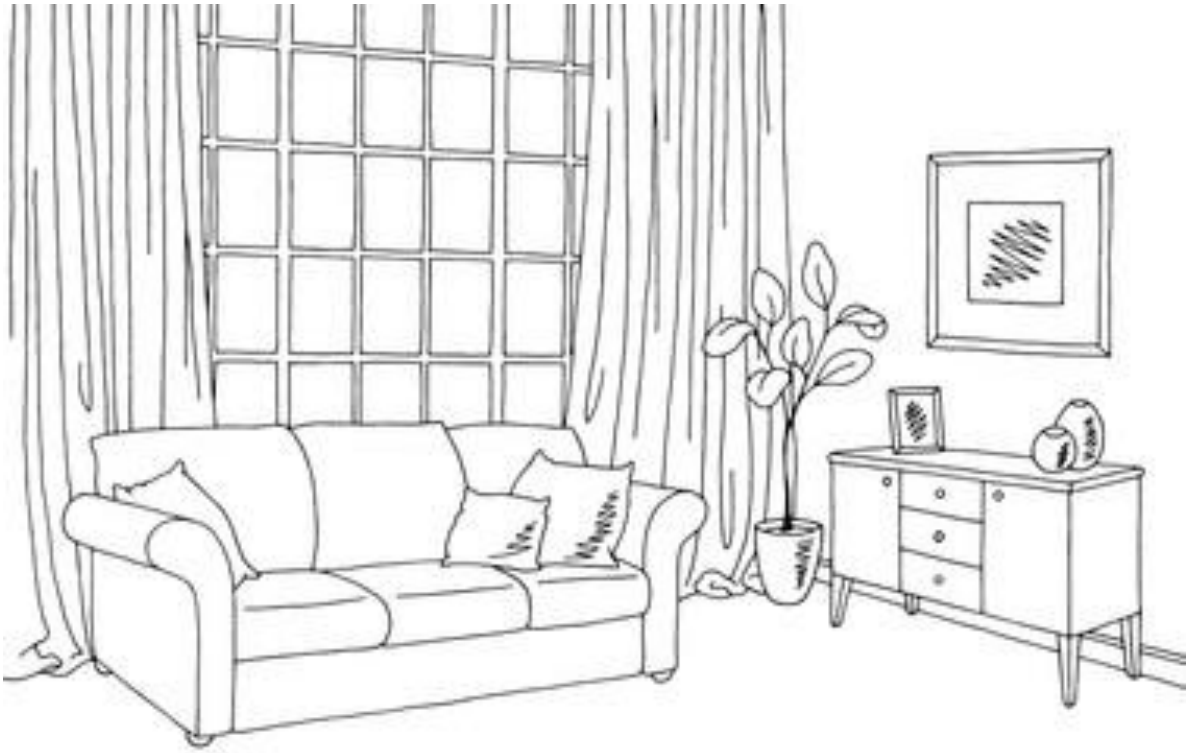

Complete the picture with a proportionate adult human figure in standing position. **(5)**

Q 6.

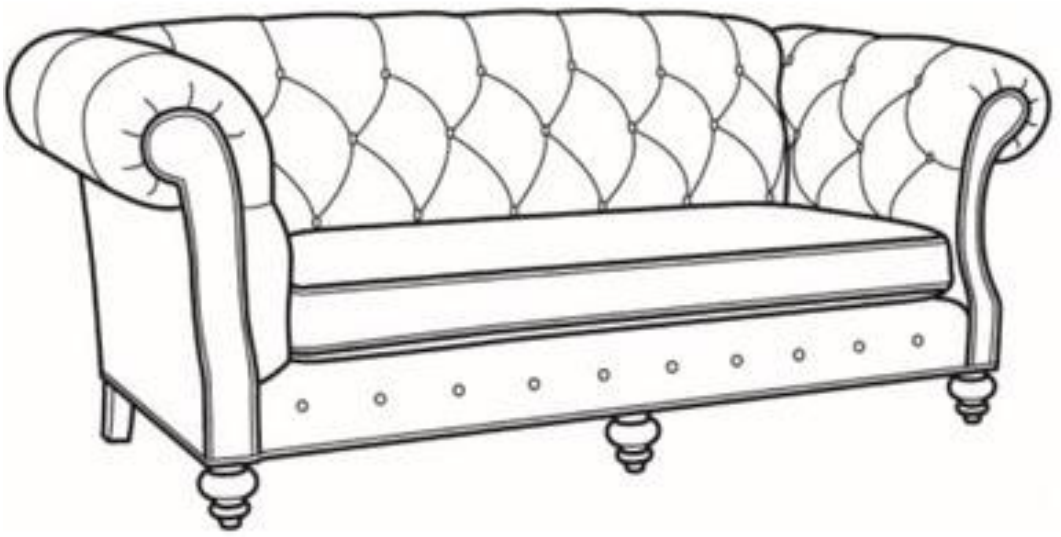

Render the given piece of furniture in any medium. **(15)**
Evaluation: neatness, colour selection, texture.

Q 7. Draw a sketch of a table and chair in space of 14 cm x 8 cm and shade it in black and white. **(10)**

University of Mumbai's
Garware Institute of Career Education and Development
P.G. Diploma in Interior Design (PGDID)
AY - 2022-2023
Entrance Exam (1st Round)

Date: 27/06/2022 **Time: 11.00 AM to 12.00 PM** **Marks: 50**

STUDENT NAME (First name – Last name) _____

SEAT NUMBER _____

EMAIL – ID _____

STUDENT MOBILE NUMBER (WhatsApp) _____

Q 1. If 2 m = 200 cm, then how much is 75 m? (Tick the correct option.) **(2)**

a) 15,000 cm b) 7,500 cm

c) 150 cm d) 750 cm

Q 2. A box of vitrified tiles contains half a dozen tiles. How many such boxes are needed to fix 1,128 tiles? **(2)**

a) 6768 boxes b) 94 boxes

c) 13,536 boxes d) 188 boxes

Q 3. Draw any interesting abstract composition with elements given below: **(10)**
Circles, rectangles and triangles.

Ans:

Q 4. Draw how the object looks from arrow side. **(6)**

A)	ANSWER
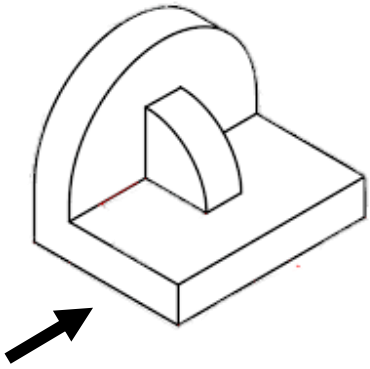	

Q 5.

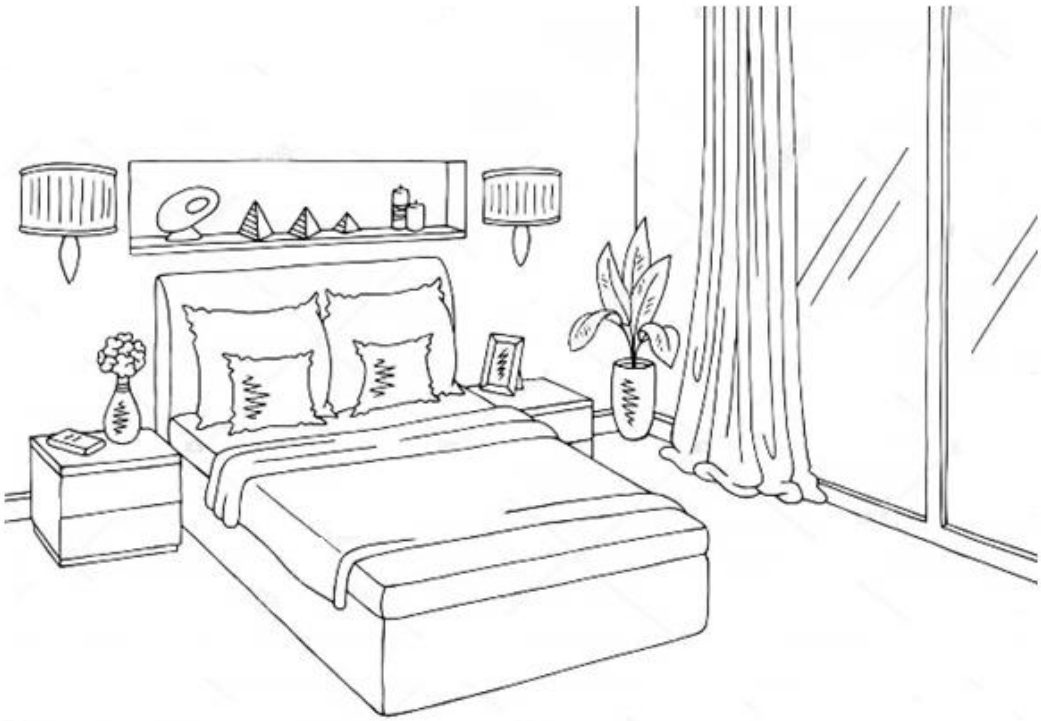

Complete the picture with a proportionate adult human figure in standing position. **(5)**

Q 6.

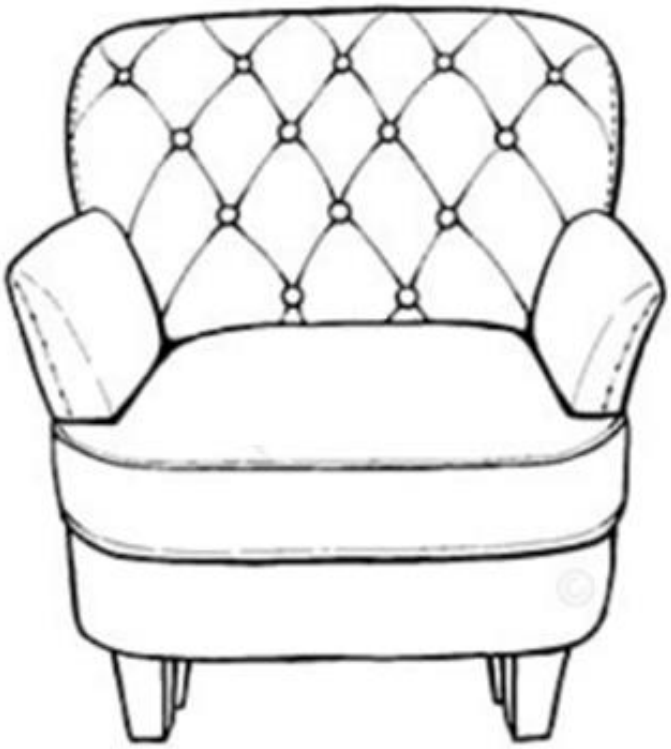

Render the given piece of furniture in any medium. **(15)**
Evaluation: neatness, colour selection, texture.

Q 7. Draw a sketch of a Study table and chair in space of 14 cm x 8 cm and shade it in black and white. **(10)**